Test your knowledge.

Quiz

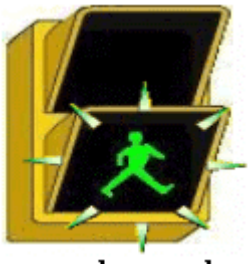

1 What should be the response of the pedestrian waiting to cross a road at a pedestrian crossing when facing the flashing signal shown below?

A. The pedestrian should enter and cross the road with caution.

B. The pedestrian should not enter the road and should to wait for the signal to change. If, however, the pedestrian has already entered the road then he/she should quickly proceed to the nearest footpath or refuge island.

C. The pedestrian should enter and cross the road quickly as the signal is about to change.

D. The pedestrian should enter and cross the road after waving at the approaching motorists, if any.

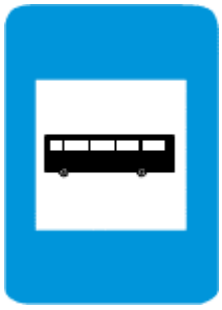

2 What does the following Road Sign mean?

A. Bus prohibited.

B. Buses Only.

C. Bus Stop.

D. Bus Lane.

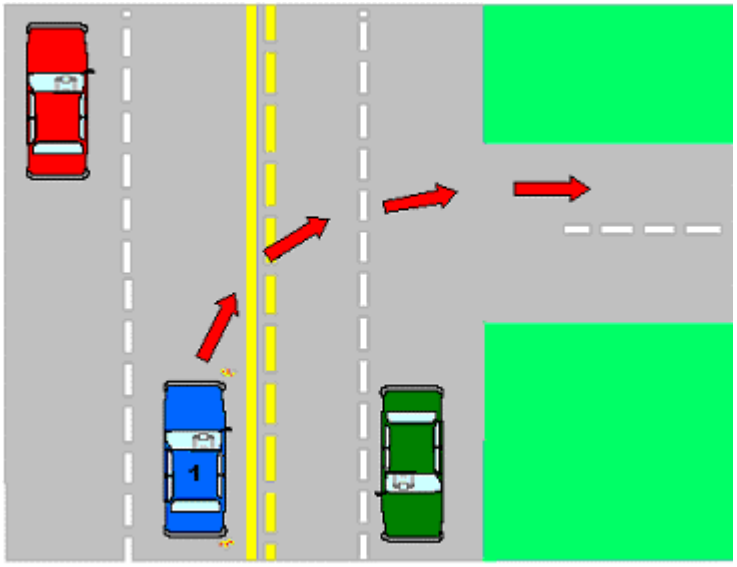

3 In the illustration is Car No.1 (Blue Car) permitted to cross-over the Yellow Centre Line and enter the street on the right along the path shown by the arrows?

A. Yes, provided the driver of Car No. 1 indicates the intention by blinking right side indicators & ensures that it is safe to turn.

B. No, it is not permitted as it involves crossing over the Yellow Double Centre Line.

C. Yes, provided there is a special road sign to indicate that right turn is permitted.

D. Yes, provided there is a special road sign to indicate that right turn is permitted and the driver of Car No. 1 indicates the intention by blinking right side indicators & ensures that it is safe to turn.

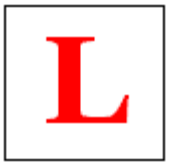

4 What does the following Sign shown to the front and the rear of the vehicle mean?

A. The vehicle belongs to a Member of the Legislative Assembly (MLA).

B. The vehicle is being driven by a minor.

C. The vehicle is being driven by a physically challenged person.

D. The vehicle is being driven by a person receiving instructions in driving.

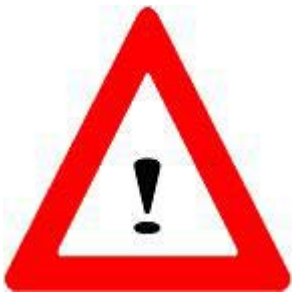

5 You find the following road sign on the road. What does it mean?

A. Checking of vehicles by Excise Department ahead.

B. Checking of vehicles by Police Department ahead.

C. Road under repair.

D. A vehicle with breakdown ahead.

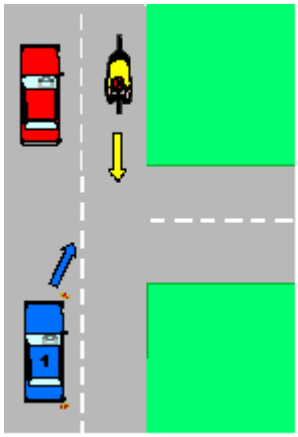

6 In the illustration which of the two the driver of Car No.1 (Blue Car) or the motorcycle driver has the Right of Way?

A. Car No.1

B. Motorcycle driver.

C. Whichever is going faster.

D. Whichever is going slower.

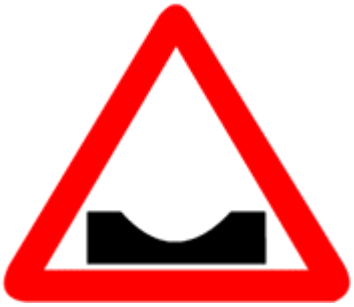

7 What does the following Road Sign mean?

A. Hump.

B. Dangerous Dip.

C. Speed Breaker Ahead.

D. Road under repair.

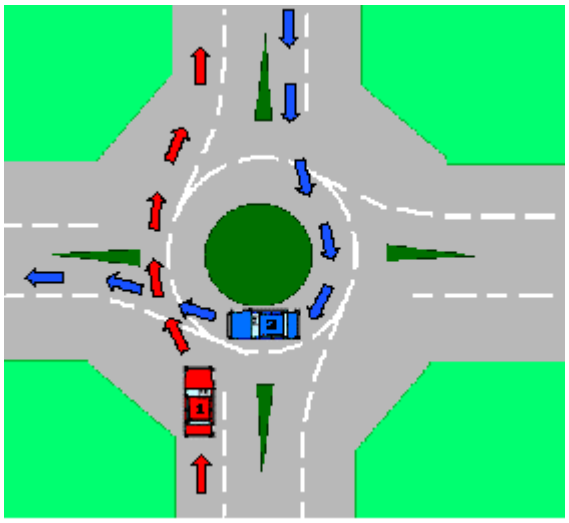

8 In the illustration on the which of the two cars no.1 & No.2 has the Right of Way?

A. Car No.1 (Red Car)

B. Car No.2 (Blue Car)

C. Whichever is going faster.

D. Whichever is going slower.

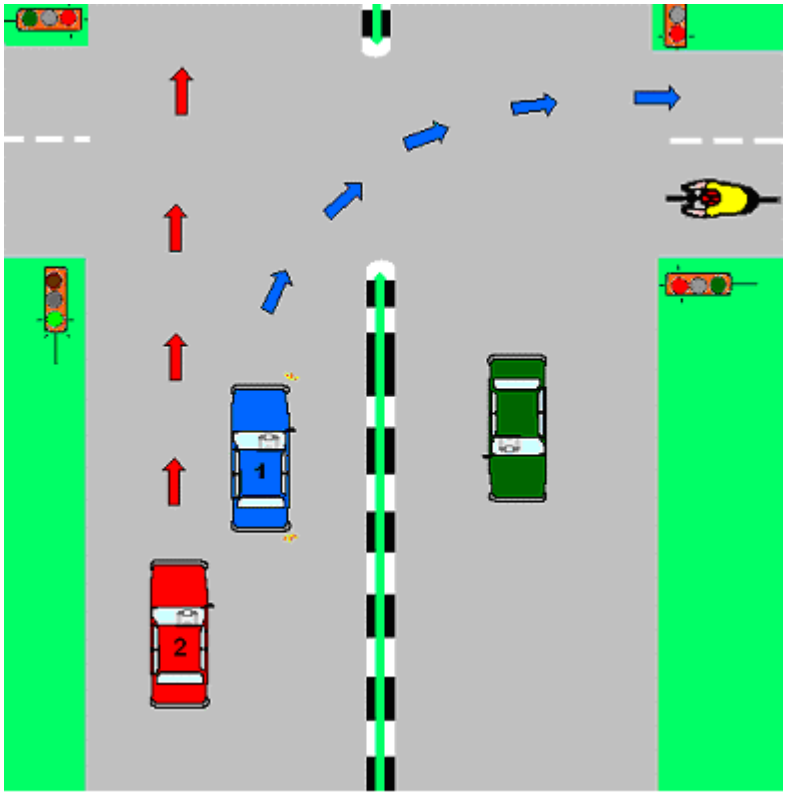

9 In the illustration is the driver of Car No.2 (Red Car) correct in overtaking Car No.1 (Blue Car) from the left?

A. Yes, as the driver of Car No.1 (Blue Car) has indicated intention to turn right and has pulled to the centre of the road.

B. No, under no circumstances can one overtake from the left. All traffic moving in the same direction can be passed only from the right.

C. Yes, but only if it

D. Yes, only if the driver of Car No.1 (Blue Car) indicates that it is safe to do so.

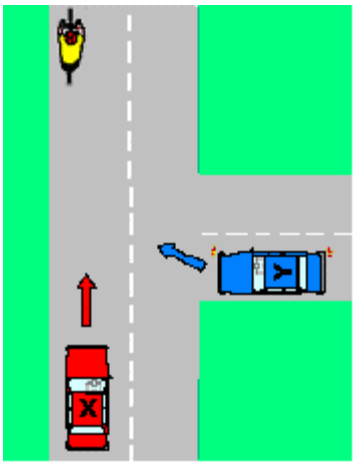

10 In the illustration which of the two cars X (Red) & Y (Blue) has the Right of Way?

A. Whichever is going faster.

B. Car Y.

C. Car X.

D. Whichever is going slower.

Submit